AVALIAÇÃO DE MATEMÁTICA PRÉ II

ALUNO.....

PROF.:TATIANA PIONER

1)

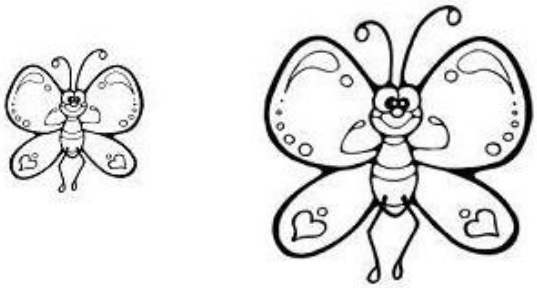

Circule a borboleta menor:

2)

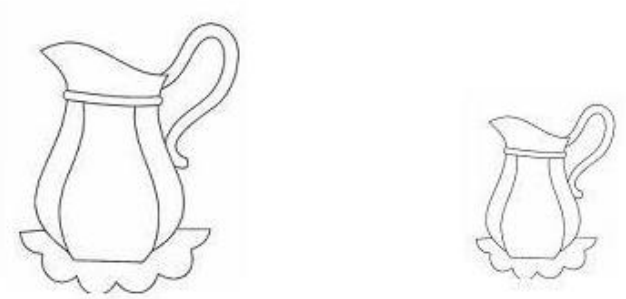

Faça uma flor na jarra maior:

3)

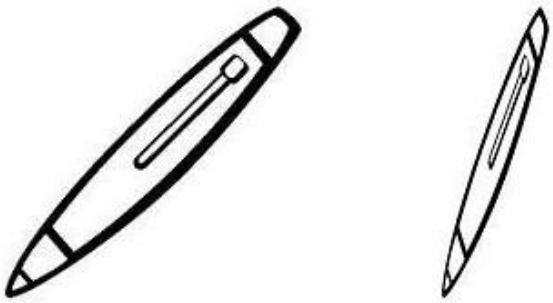

Circule a caneta mais fina:

4)

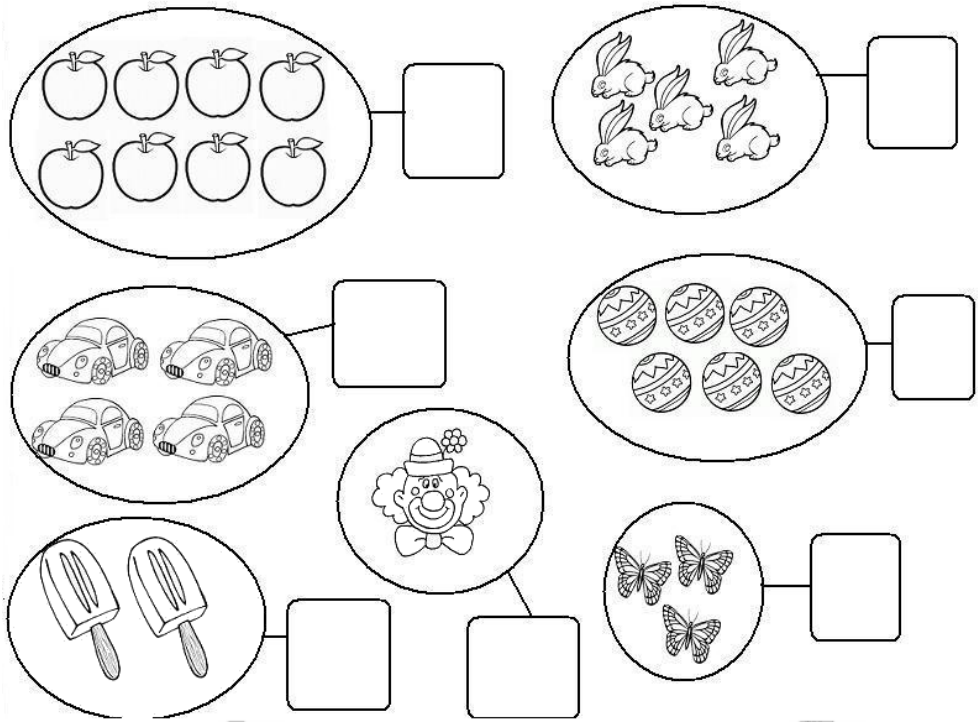

ESCREVA O NUMERAL CORRESPONDENTE:

5-

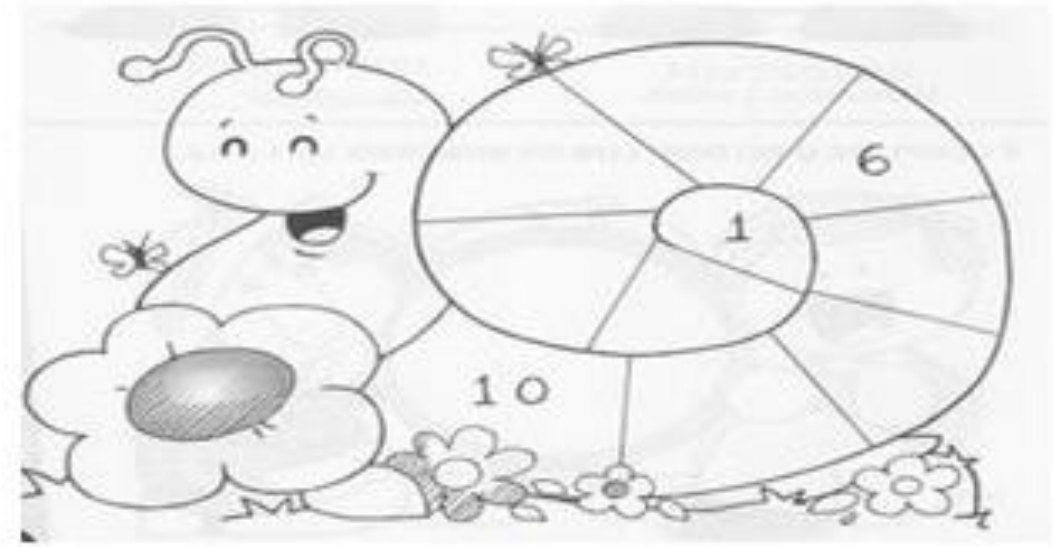

COMPLETE:

6-

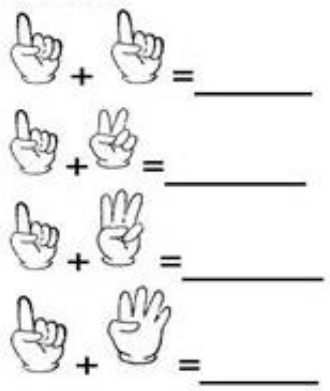

VAMOS SOMAR:

7-

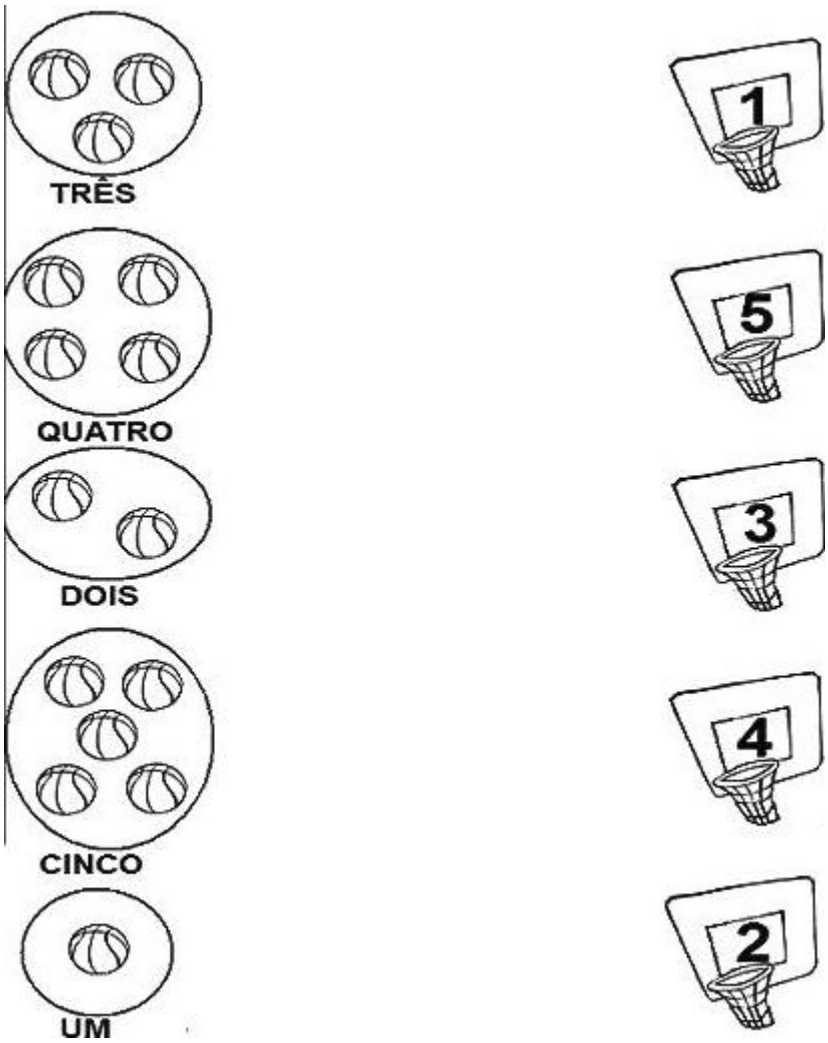

LIGUE:

8-

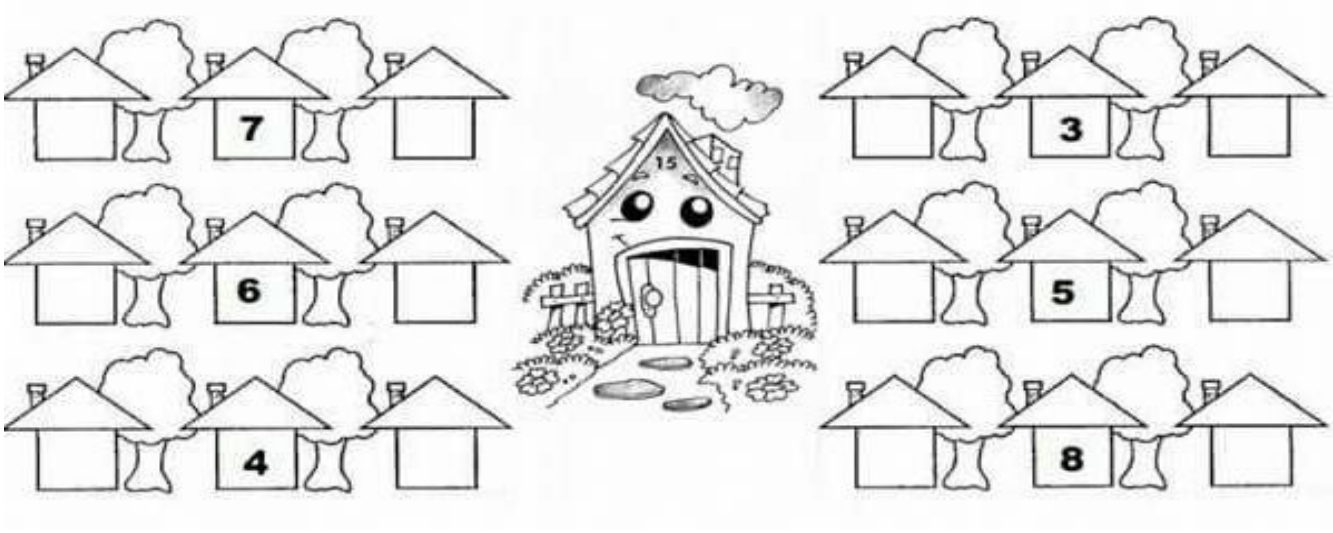

COMPLETE COM O QUE VEM ANTES E DEPOIS:

9-

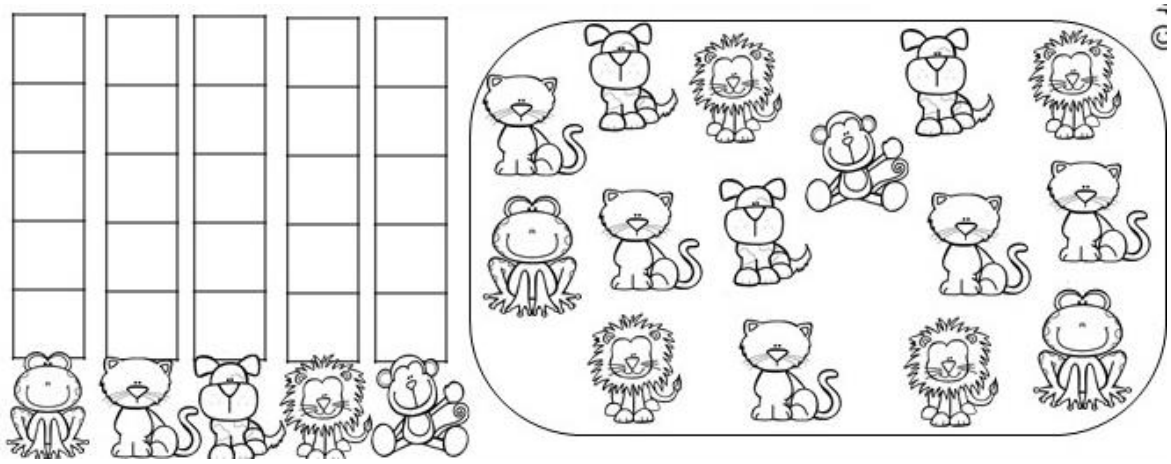

PINTE NO GRÁFICO A QUANTIDADE DE ANIMAIS:

10-

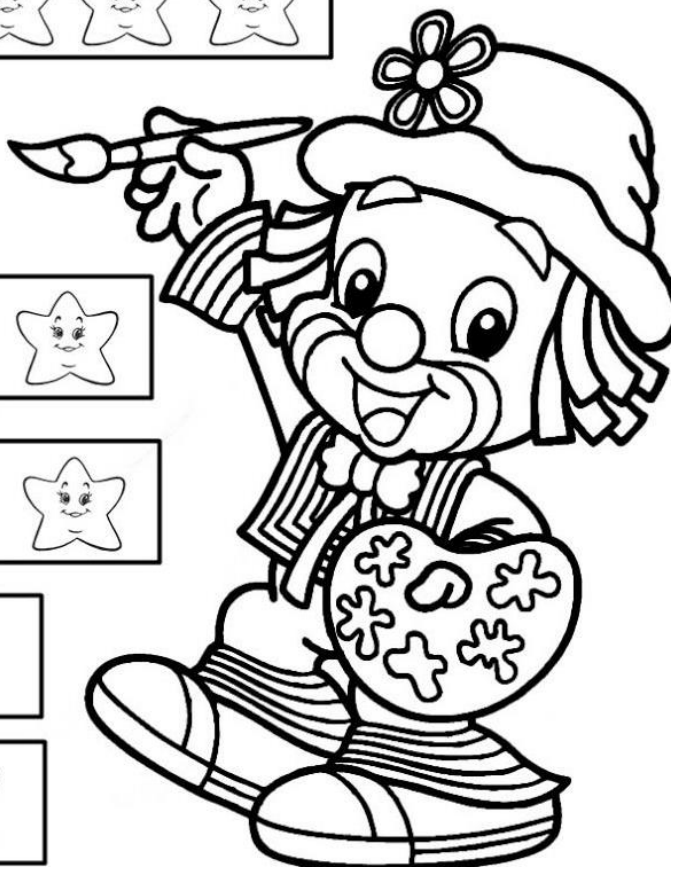

PINTE DE ACORDO COM O NUMERAL INDICADO:

10

7

9

8

6

2

4

5

3

1

ESCOLA: _____

TURMA: _____ PROFESSOR(A): _____

EU SOU: _____

COLORINDO...

1-

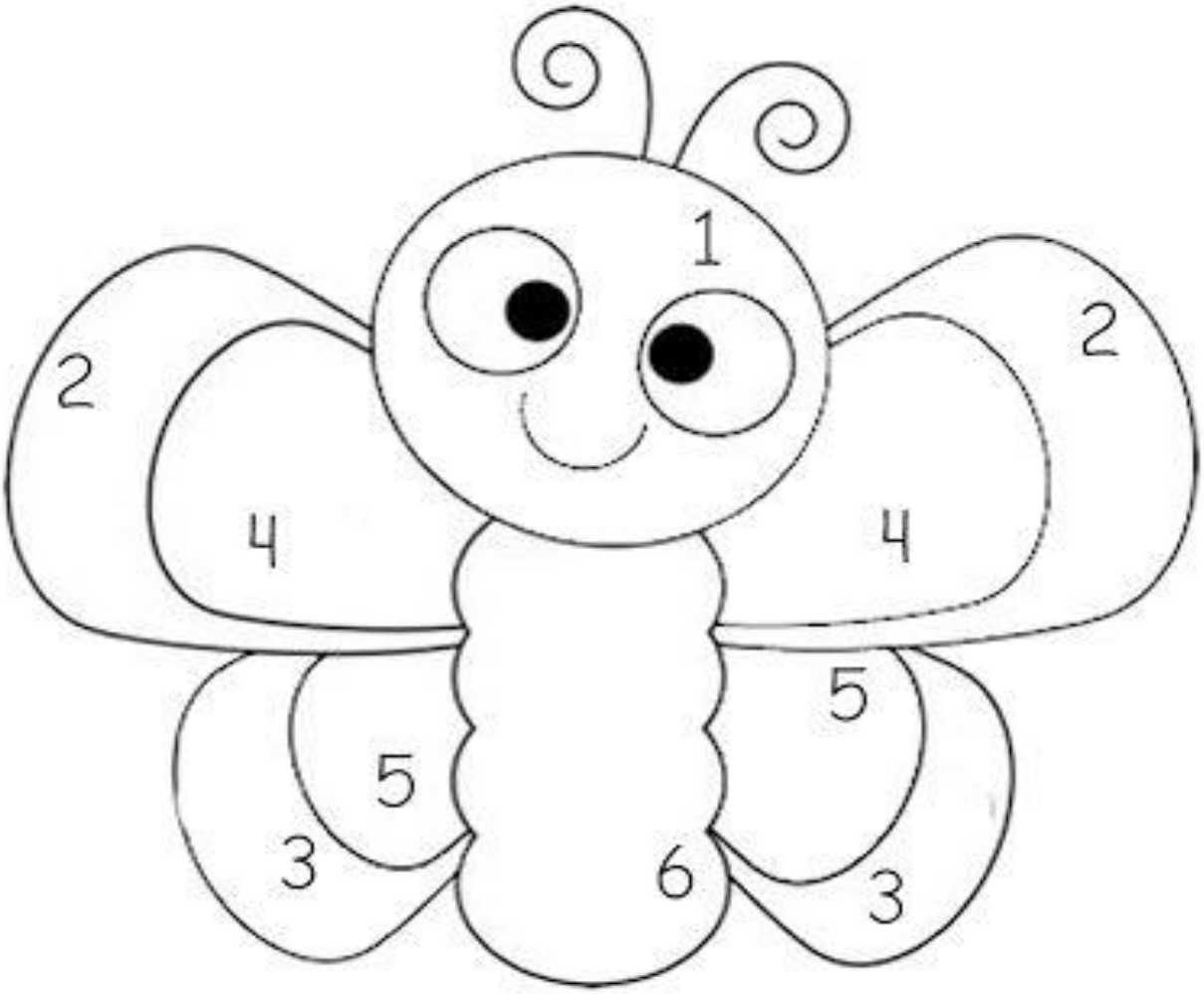

PINTE SEGUINDO A LEGENDA:

1	2	3	4	5	6
AMARELO	VERMELHO	LILÁS	LARANJA	ROSA	AZUL

www.aartedeensinareaprender.com

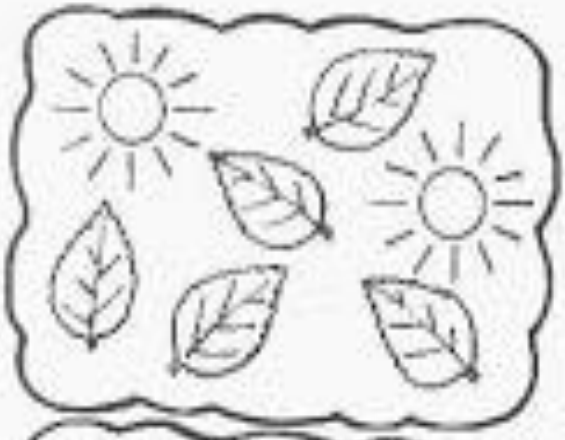

- Observar os conjuntos e completar o quadro:

MODELO:

2	5	7

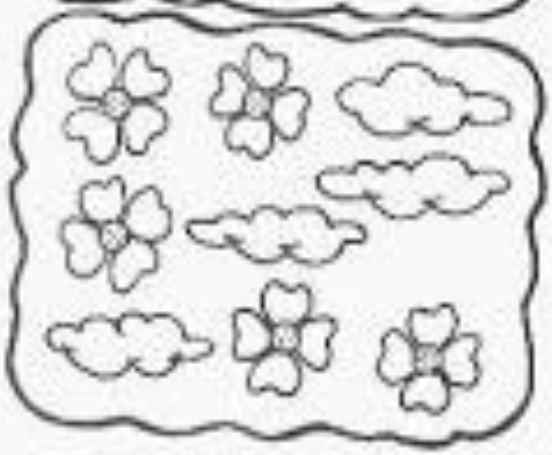

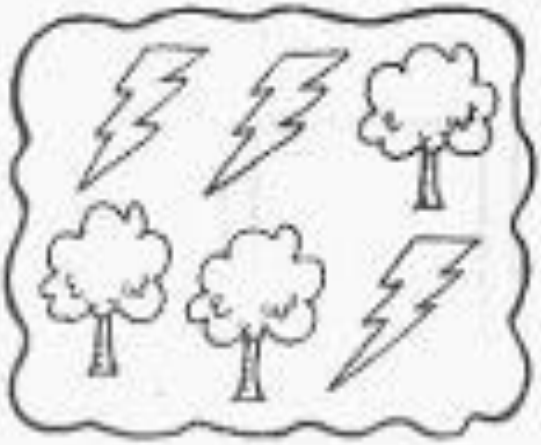

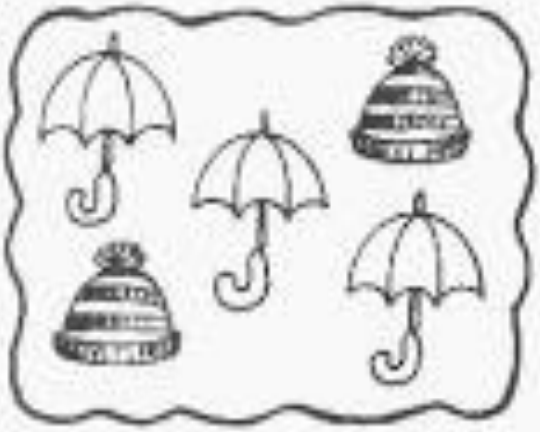

Escola: _____

Data: _____ Turma: _____ EDUCALUNOS.COM

Aluno: _____

Conte quantas figuras tem em cada conjunto e pinte o quadrinho com o número correspondente.

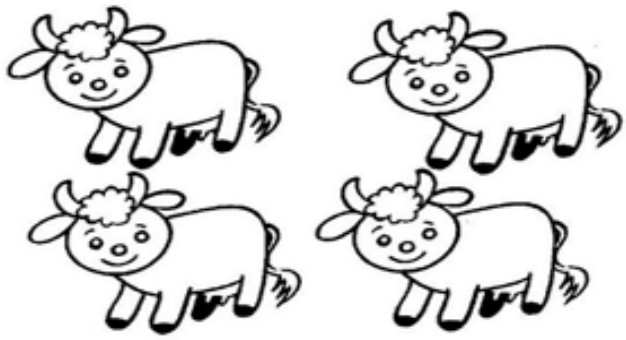

3	6
5	4

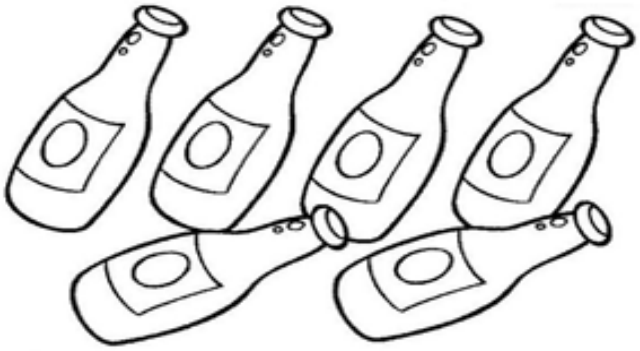

5	4
3	6

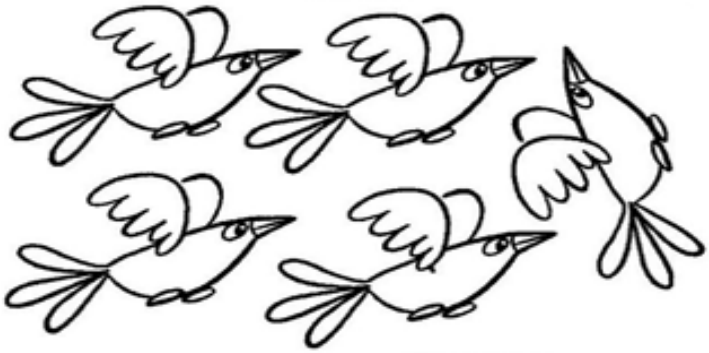

6	5
4	3